Name _____

Grade **3**
Readiness Test

1. Keith writes an equation. The sum is an even number greater than 16. Which equation does Keith write?

Ⓐ $7 + 7 = ?$

Ⓑ $9 + 9 = ?$

Ⓒ $7 + 8 = ?$

Ⓓ $8 + 9 = ?$

2. Connor's garden has 5 rows of tomato plants with 3 plants in each row.

How many tomato plants does Connor have?

Ⓐ 15 tomato plants

Ⓑ 12 tomato plants

Ⓒ 8 tomato plants

Ⓓ 3 tomato plants

3.

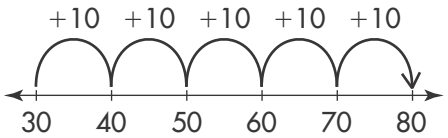

Which equation does this number line show?

Ⓐ $30 + 30 = 60$

Ⓑ $30 + 50 = 80$

Ⓒ $40 + 50 = 90$

Ⓓ $50 + 50 = 100$

4. Chloe has 15 stamps. She uses 9 stamps to mail letters.

Which addition fact can help you find how many stamps Chloe has left?

Ⓐ $9 + 9 = 18$

Ⓑ $5 + 10 = 15$

Ⓒ $15 + 4 = 19$

Ⓓ $9 + 6 = 15$

5. Tanika has 16 tulips. She gives 7 tulips to a friend. How many tulips does she have left?

Ⓐ 7 tulips

Ⓑ 8 tulips

Ⓒ 9 tulips

Ⓓ 10 tulips

6. One school bus has 42 students. Another school bus has 29 students. A third school bus has 18 students. How many students are there in all?

Ⓐ 69 students

Ⓑ 79 students

Ⓒ 89 students

Ⓓ 99 students

Copyright © by Savvas Learning Company LLC. All Rights Reserved.

Name _____

7.

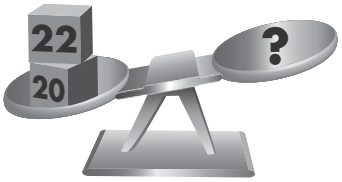

Use mental math. Which weights can you put on the scale to make it balance?

Ⓐ 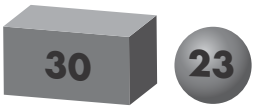

Ⓑ 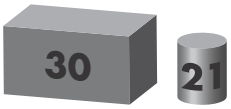

Ⓒ 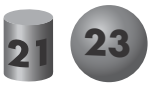

Ⓓ 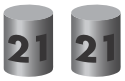

8. José has 18 pennies. His aunt gives him 47 more pennies. Then José spends 21 of the pennies.

How many pennies does José have now?

Ⓐ 39 pennies

Ⓑ 44 pennies

Ⓒ 50 pennies

Ⓓ 86 pennies

9. Choose the subtraction problem that you can solve by regrouping.

Ⓐ $29 - 18$

Ⓑ $52 - 40$

Ⓒ $75 - 23$

Ⓓ $63 - 14$

10.

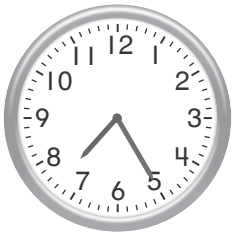

Iris exercises in the morning at the time shown on the clock.

What time does Iris exercise?

Ⓐ 5:35 A.M.

Ⓑ 7:25 A.M.

Ⓒ 5:35 P.M.

Ⓓ 7:25 P.M.

11. Deena has 71 beads. Cara has 17 fewer beads than Deena.

Which equation can you use to find how many beads Cara has?

Ⓐ $17 + 60 = 77$

Ⓑ $17 + 54 = 71$

Ⓒ $17 + 17 = 34$

Ⓓ $71 + 17 = 88$

12. Ming picks 45 raspberries. She eats 12 of the raspberries. Then she picks 8 more raspberries.

Which pair of equations shows a way to find how many raspberries Ming has now?

Ⓐ $45 + 12 = 57; 57 + 8 = 65$

Ⓑ $45 + 12 = 57; 57 - 8 = 49$

Ⓒ $45 - 12 = 33; 33 + 8 = 41$

Ⓓ $45 - 12 = 33; 33 - 8 = 25$

Copyright © by Savvas Learning Company LLC. All Rights Reserved.

Name _____

13.

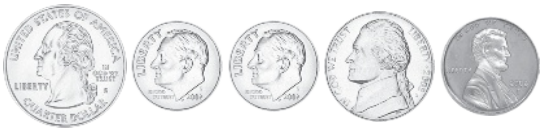

Alex has these coins. How much money does Alex have?

Ⓐ 65¢

Ⓑ 56¢

Ⓒ 51¢

Ⓓ 46¢

14. A restaurant has 57 eggs. The cook uses 29 of the eggs to make breakfasts. How many eggs are left?

Ⓐ 28 eggs

Ⓑ 32 eggs

Ⓒ 38 eggs

Ⓓ 86 eggs

15. Carlos needs 95 paper clips for a math project. He has 37 paper clips and his teacher gives him 18 paper clips. How many more paper clips does Carlos need?

Ⓐ 40 more paper clips

Ⓑ 55 more paper clips

Ⓒ 58 more paper clips

Ⓓ 77 more paper clips

16.

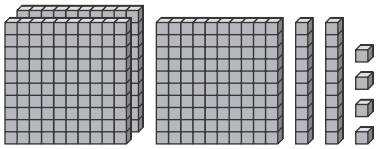

Which is the standard form of the number shown by the blocks?

Ⓐ 324

Ⓑ three hundred twenty-four

Ⓒ 342

Ⓓ $300 + 20 + 4$

17. Haley wants to find $63 - 16$. How can she regroup 63?

Ⓐ 5 tens and 3 ones

Ⓑ 5 tens and 13 ones

Ⓒ 6 tens and 3 ones

Ⓓ 6 tens and 13 ones

18. Which of these statements is true?

Ⓐ $734 > 743$

Ⓑ $816 = 681$

Ⓒ $652 < 625$

Ⓓ $431 > 418$

Copyright © by Savvas Learning Company LLC. All Rights Reserved.

Name _____

19. Which equals 100 less than 825?

Ⓐ $800 + 10 + 5$

Ⓑ $700 + 20 + 5$

Ⓒ $700 + 10 + 5$

Ⓓ $600 + 20 + 5$

20. Marco is playing a trivia game. He gives a wrong answer and loses 165 points. Now he has 389 points. How many points did Marco have before he gave a wrong answer?

Ⓐ 224 points

Ⓑ 444 points

Ⓒ 454 points

Ⓓ 554 points

21.

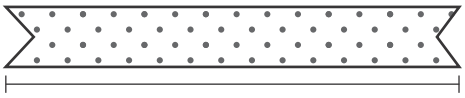

Use a ruler to measure the length of the ribbon in centimeters. Which is the correct measurement?

Ⓐ 2 centimeters

Ⓑ 4 centimeters

Ⓒ 6 centimeters

Ⓓ 8 centimeters

22. Brody is skip counting. He writes 480, 485, 490, 495, 500. What number should Brody write next?

Ⓐ 501

Ⓑ 502

Ⓒ 505

Ⓓ 510

23. Ben is 47 inches tall. Mayumi is 3 inches taller than Ben. Scott is 4 inches shorter than Mayumi.

How tall is Scott?

Ⓐ 40 inches

Ⓑ 46 inches

Ⓒ 51 inches

Ⓓ 54 inches

24.

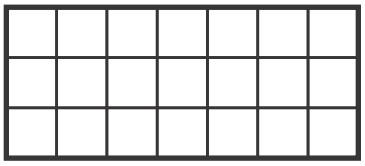

Which equation can be used to find the number of squares in the rows and columns of the rectangle?

Ⓐ $3 + 7 = 10$

Ⓑ $3 + 3 + 3 + 3 + 3 + 3 = 18$

Ⓒ $7 + 7 + 7 = 21$

Ⓓ $3 + 3 + 3 + 7 + 7 = 23$

Copyright © by Savvas Learning Company LLC. All Rights Reserved. 3

Name _____

25. Mr. Lee's farm has 384 baby chicks. Ms. Rudin's farm has 25 more baby chicks than Mr. Lee's farm. How many baby chicks do they have in all?

Ⓐ 409 baby chicks

Ⓑ 743 baby chicks

Ⓒ 793 baby chicks

Ⓓ 818 baby chicks

26. Natalie draws a polygon with more than 4 sides and fewer angles than a hexagon. Which shape does she draw?

Ⓐ triangle

Ⓑ pentagon

Ⓒ square

Ⓓ quadrilateral

27.

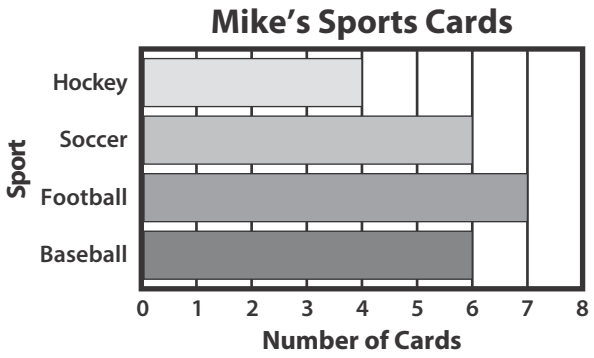

Mike collects sports cards. How many more football cards than hockey cards does Mike have?

Ⓐ 2 more cards

Ⓑ 3 more cards

Ⓒ 4 more cards

Ⓓ 5 more cards

28. Which difference is equal to 429?

Ⓐ 945 − 516

Ⓑ 721 − 302

Ⓒ 880 − 461

Ⓓ 520 − 101

29. Last year, Tim planted a tree that was 69 inches tall. This year, the tree is 82 inches tall. How many inches did the tree grow?

Ⓐ 151 inches

Ⓑ 82 inches

Ⓒ 23 inches

Ⓓ 13 inches

30.

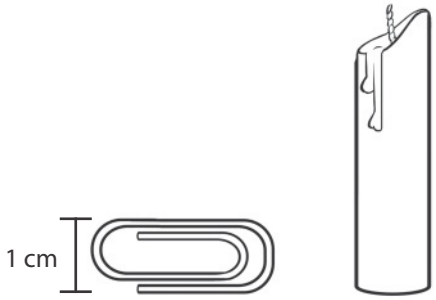

Estimate. About how tall is the birthday candle?

Ⓐ about 2 centimeters

Ⓑ about 4 centimeters

Ⓒ about 8 centimeters

Ⓓ about 10 centimeters

Copyright © by Savvas Learning Company LLC. All Rights Reserved.

Name _____

31. Ava surveyed students about their favorite drink. She made a picture graph to show the results. Which sentence is true?

Favorite Drink	
Water	
Apple Juice	
Milk	
Orange Juice	
Each = 1 student	

Ⓐ 7 students voted for apple juice.

Ⓑ 25 students voted in all.

Ⓒ 4 more students voted for milk than for orange juice.

Ⓓ Water was the least popular drink.

32. Use mental math. Which equals 10 less than 573?

Ⓐ 473

Ⓑ 563

Ⓒ 572

Ⓓ 583

33. Which units would you need the most of to measure the length of a rug?

Ⓐ inches

Ⓑ feet

Ⓒ yards

Ⓓ You would need the same number of inches, feet, and yards.

34.

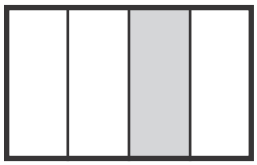

The rectangle is divided into equal shares. What share of the rectangle is shaded?

Ⓐ one half

Ⓑ one third

Ⓒ one fourth

Ⓓ one whole

35. Vincent has five bills in his wallet. The total value is $60. He has two $20 bills and two $5 bills.

Which is his fifth bill?

Ⓐ $20 bill

Ⓑ $10 bill

Ⓒ $5 bill

Ⓓ $1 bill

36. Jen has two red ribbons. Each one is 16 inches long. She has a blue ribbon that is 24 inches long. What is the total length of Jen's ribbons?

Ⓐ 32 inches

Ⓑ 40 inches

Ⓒ 56 inches

Ⓓ 64 inches

Copyright © by Savvas Learning Company LLC. All Rights Reserved.